Name: _____

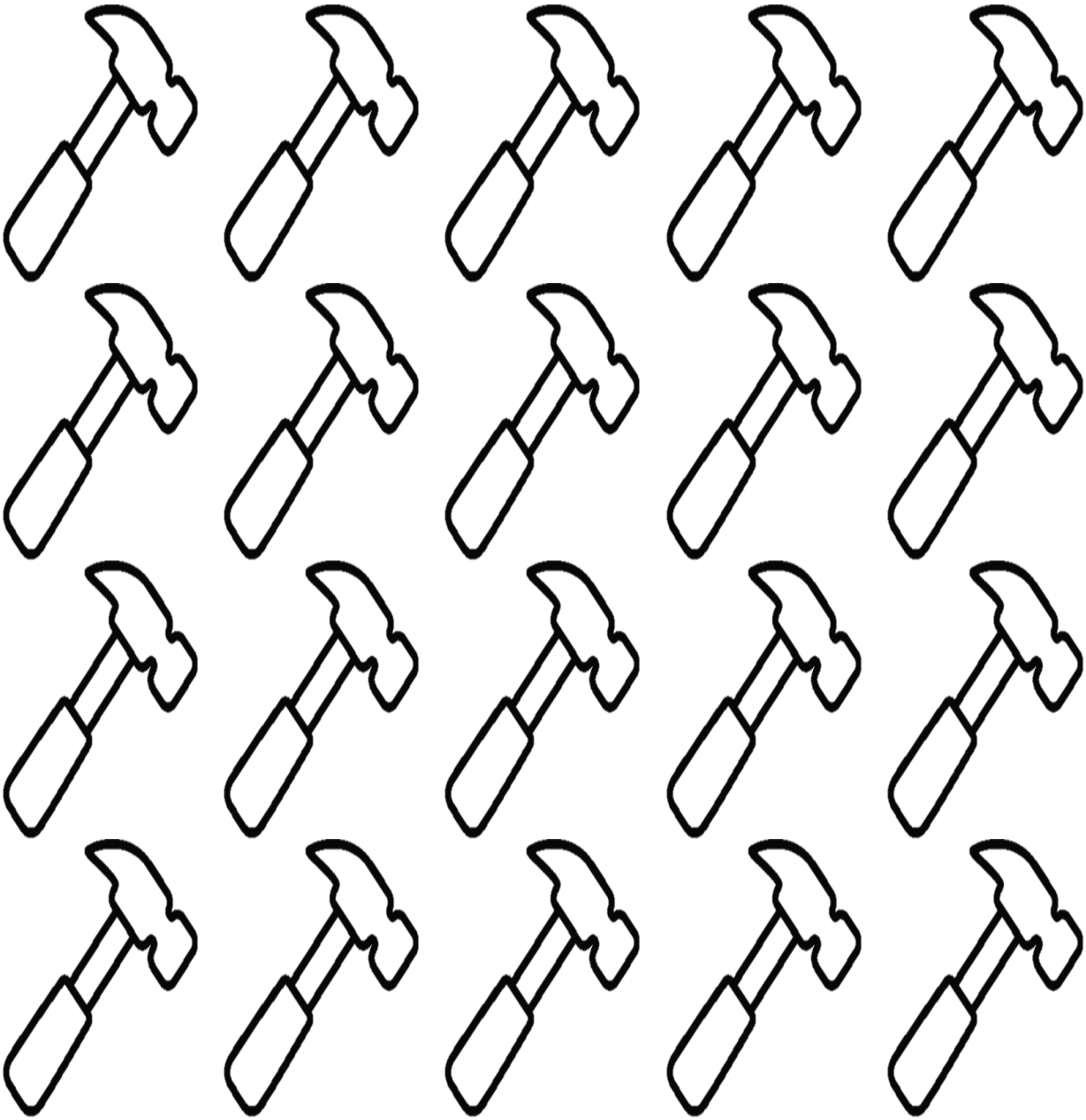

Instructions: Count and colour the **20** hammers.

20	**twenty**

MINISTRY OF EDUCATION

Name: _____

Instructions: Circle all the numeral **20's.** Trace then write the numeral and number name **twenty.**

20

20	18	15	16	12
11	20	14	20	15
13	10	20	14	20
10	20	12	19	17
13	16	17	11	20

20 twenty

20 twenty

20 twenty

Name: _____

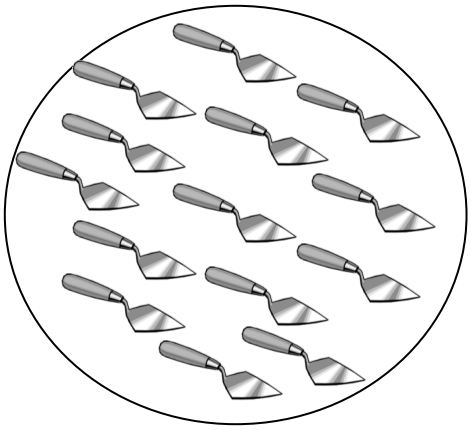

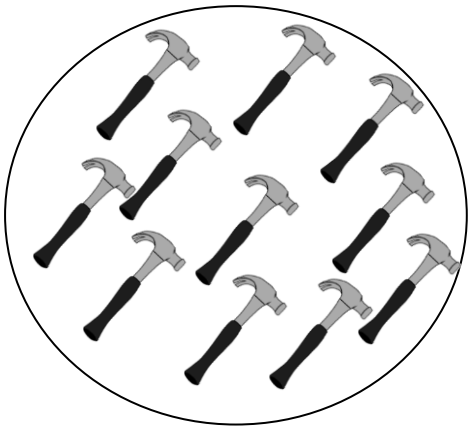

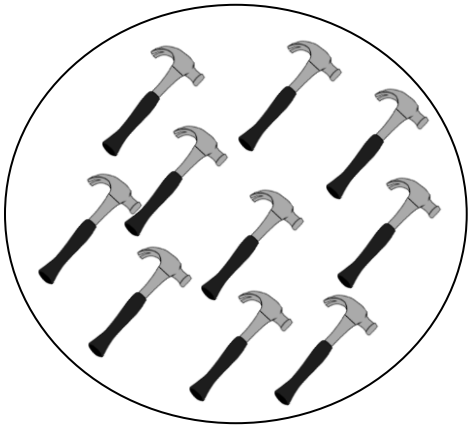

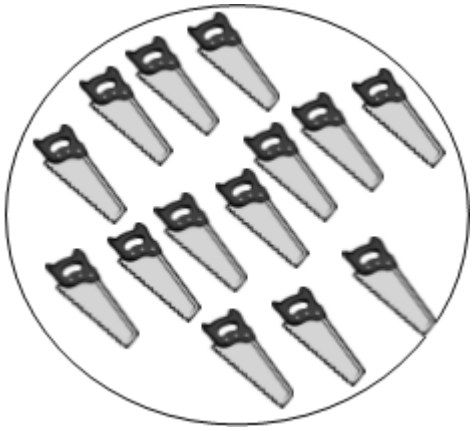

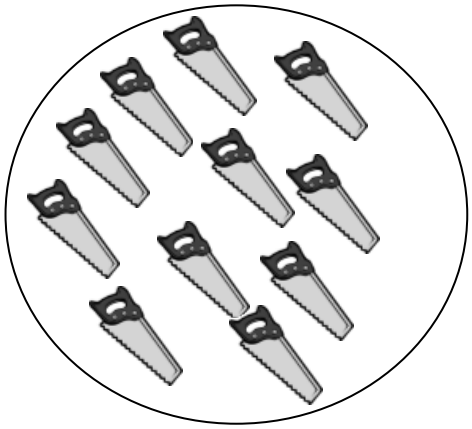

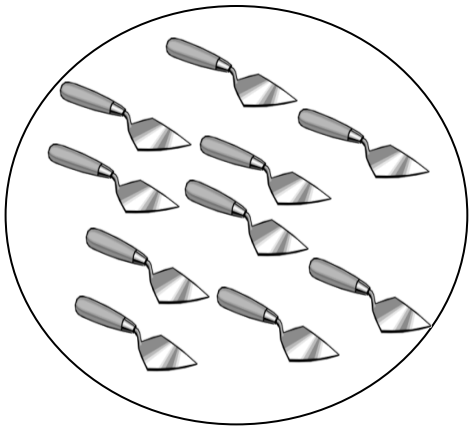

Instructions: Match the sets that have the same amount.

Name: _____

Instructions: Count then put an X on the numeral to show how many.

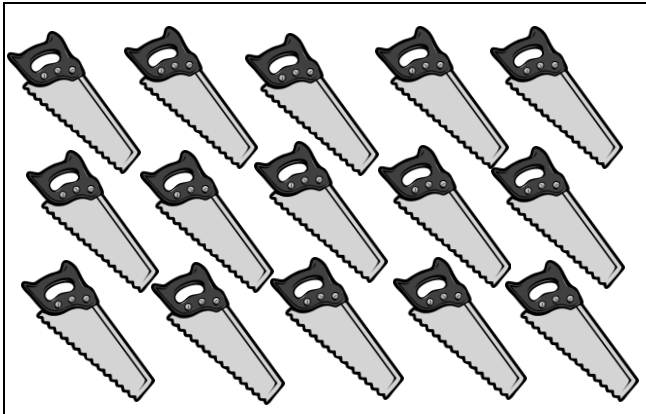

14 15 16

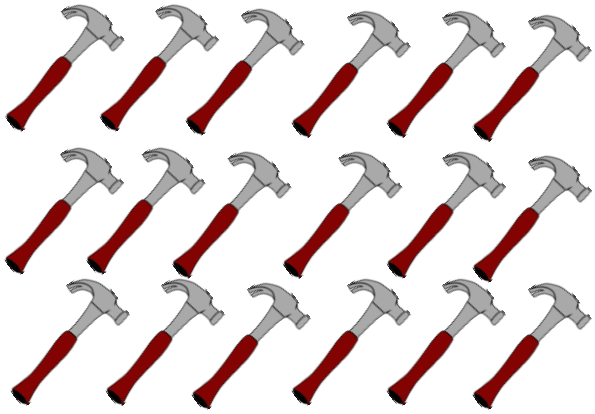

18 19 20

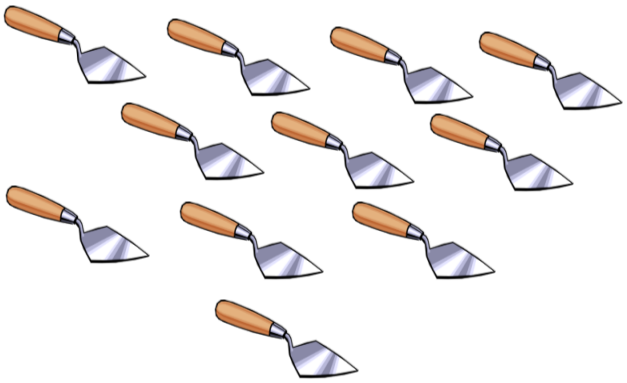

13 11 14

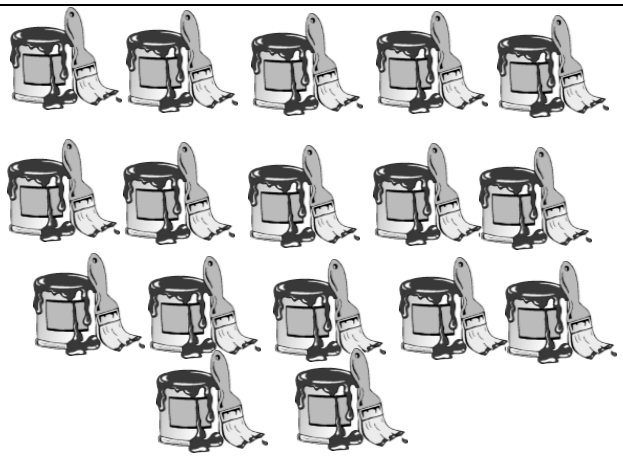

17 16 14

Name: _____

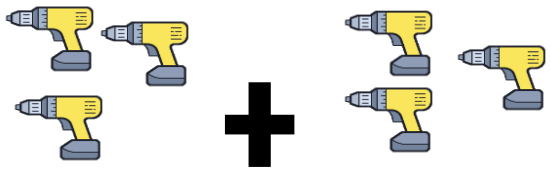

Instructions: Count then solve the problems. Circle the correct answer to complete the number sentence. The first one was done for you.

3 + 3 =

6

5

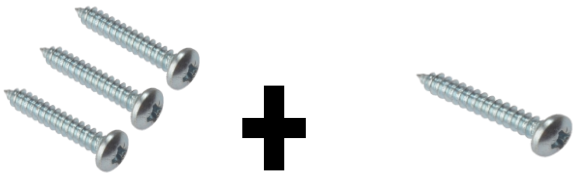

3 + 1 =

5

4

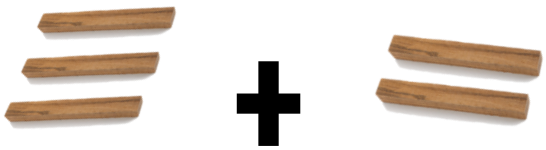

3 + 2 =

6

5

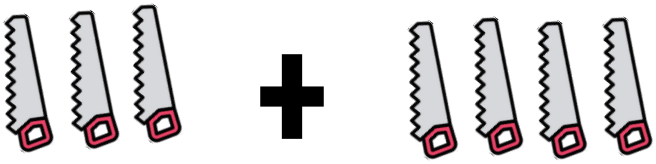

3 + 4 =

7

5

MINISTRY OF EDUCATION